Practice Your Addition, 1 to 10 - Grid #1

Add the two numbers together for each problem. Write your answer in the blank space. Then add up the shapes and draw the answer. See Example 1.

Example 1. 2 2 = 4 =	2. 4 2 = ___ = ___
3. 1 4 = ___ = ___	4. 2 4 = ___ = ___
5. 4 3 = ___ = ___	6. 7 1 = ___ = ___
7. 6 3 = ___ = ___	8. 6 2 = ___ = ___

Now make up some more addition problems with your own shapes. Don't forget to color them in!

© 2007 - 2018 Education.com